Expressing Fractions as Words

Name:

Write the shaded amount in word form.

Ex)

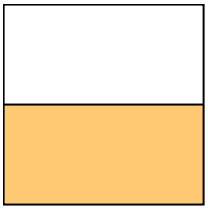

1)

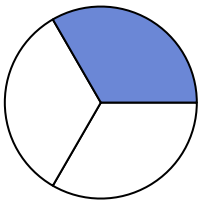

2)

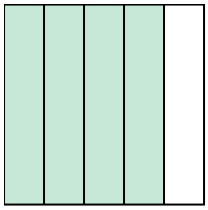

3)

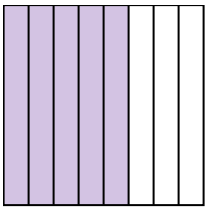

4)

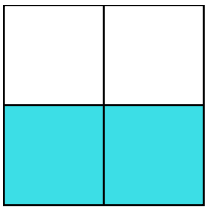

5)

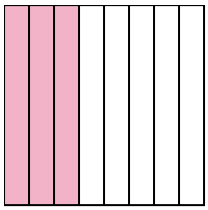

6)

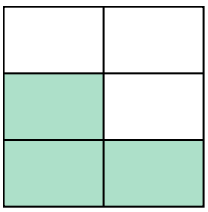

7)

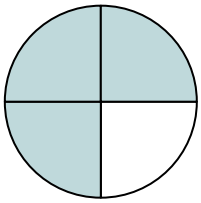

8)

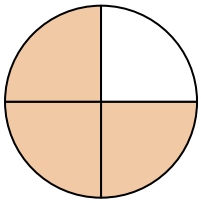

9)

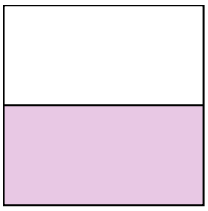

10)

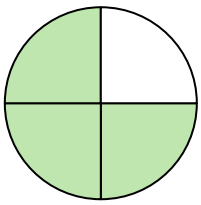

11)

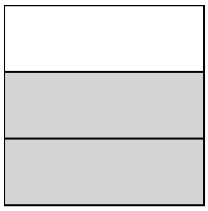

12)

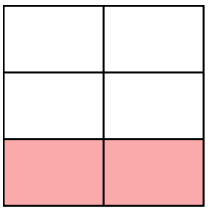

13)

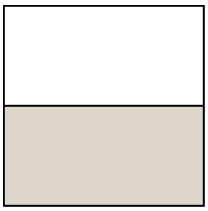

14)

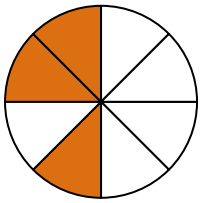

Answers

Ex. one-half

1. _____
2. _____
3. _____
4. _____
5. _____
6. _____
7. _____
8. _____
9. _____
10. _____
11. _____
12. _____
13. _____
14. _____

1-10	93	86	79	71	64	57	50	43	36	29
11-14	21	14	7	0						

Expressing Fractions as Words

Name: **Answer Key**

Write the shaded amount in word form.

Ex)

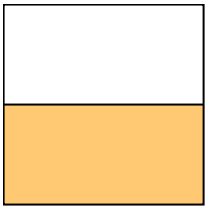

1)

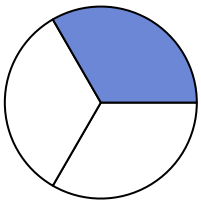

2)

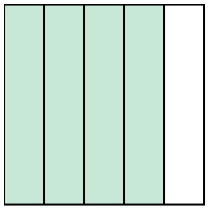

3)

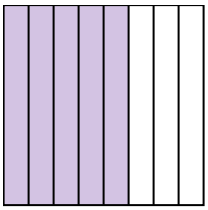

4)

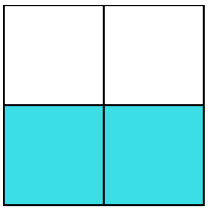

5)

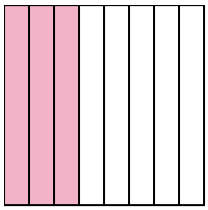

6)

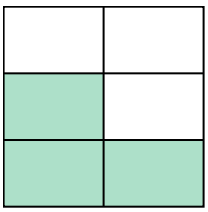

7)

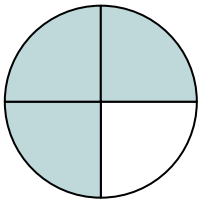

8)

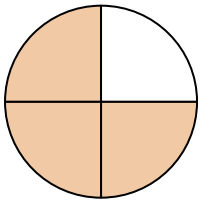

9)

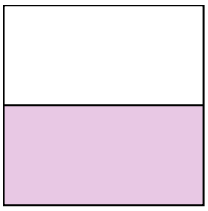

10)

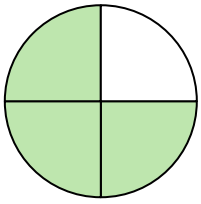

11)

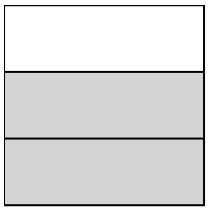

12)

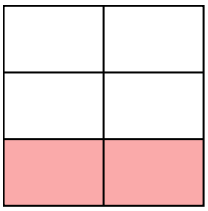

13)

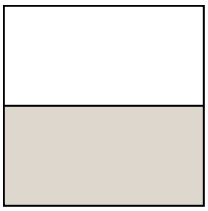

14)

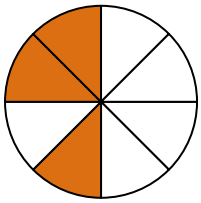

Answers

Ex. one-half

1. one-third
2. four-fifths
3. five-eighths
4. two-thirds
5. three-eighths
6. three-fifths
7. three-fourths
8. three-fourths
9. one-half
10. three-fourths
11. two-thirds
12. two-fifths
13. one-half
14. three-eighths

1-10	93	86	79	71	64	57	50	43	36	29
11-14	21	14	7	0						